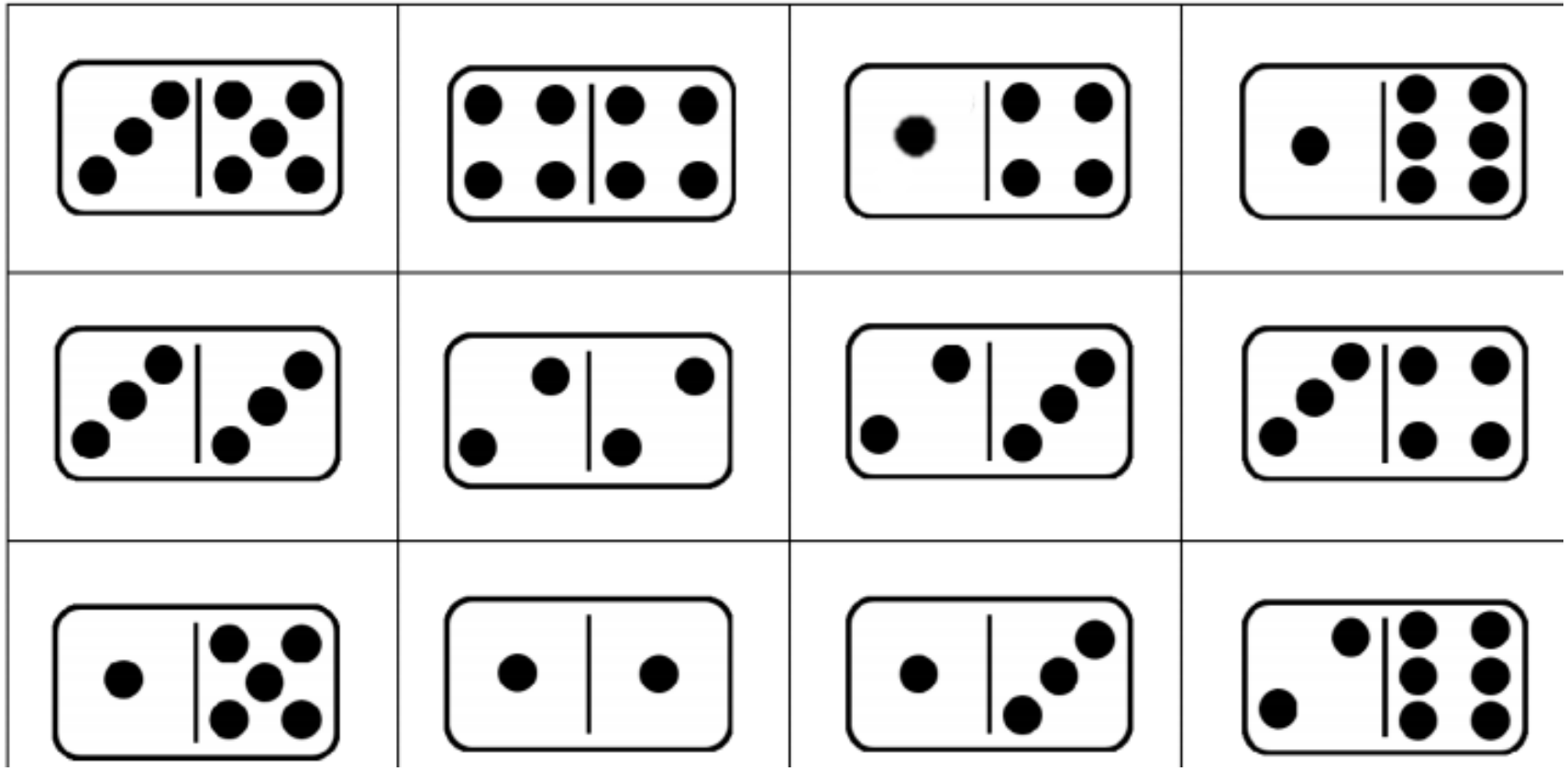

How many spots do the dominoes have on each side?

How many do they have altogether?

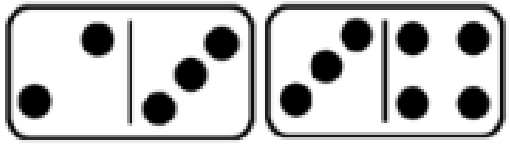

Use the dominoes to fill the track.

Touching ends must match.

Can you make a complete circuit?